10 This bar chart shows how many people went to a school play.

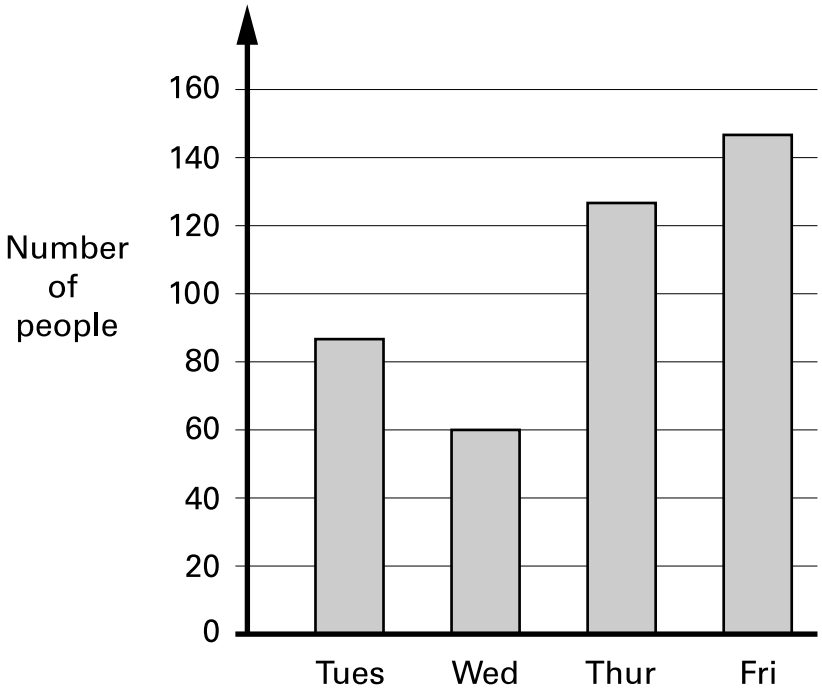

Estimate the number of people who went there on **Thursday** and **Friday** altogether.

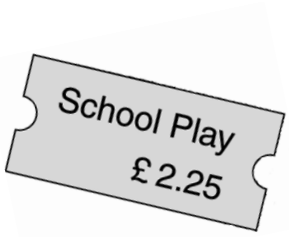

10a
1 mark

Each person paid **£2.25** for a ticket to get in.

How much **ticket money** was collected on **Wednesday**?

Show your **method.** You may get a mark.

£

10b
2 marks

11

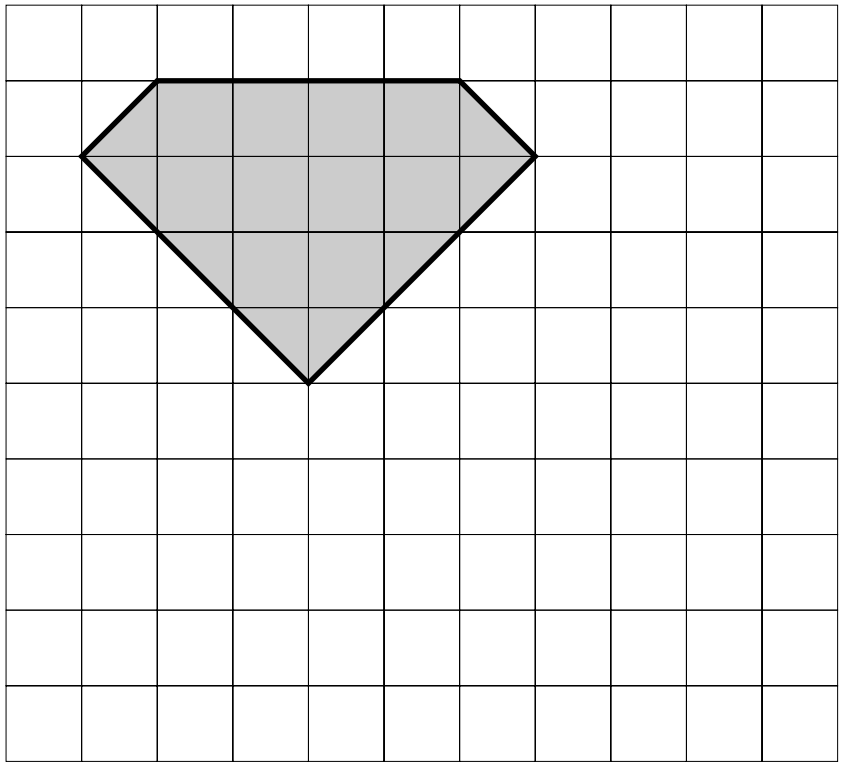

On the grid, draw a **rectangle** which has the **same area** as this shaded pentagon.

Use a ruler.

11

1 mark

12 Nadia is working with **whole** numbers.

She says,

'If you add a two-digit number to a two-digit number you cannot get a four-digit number'.

Is she correct? Circle Yes or No. Yes / No

Explain why.

. . . . . .

. . . . . .

. . . . . .

12

1 mark

Total

13 Look at each of these diagrams.

Put a tick (✓) if it is the **net of a square based pyramid**.
Put a cross (✘) if it is **not**.

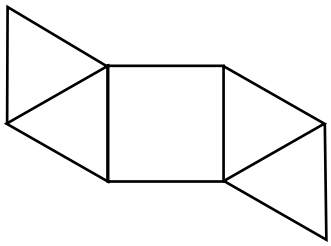

. . . . . .

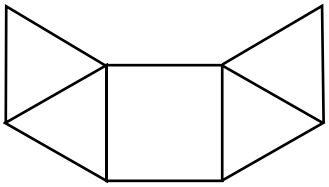

. . . . . .

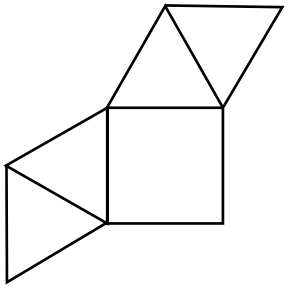

. . . . . .

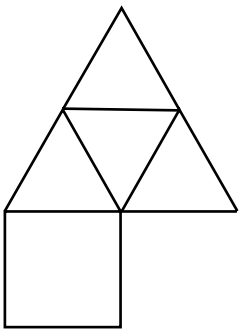

. . . . . .

13

2 marks

14

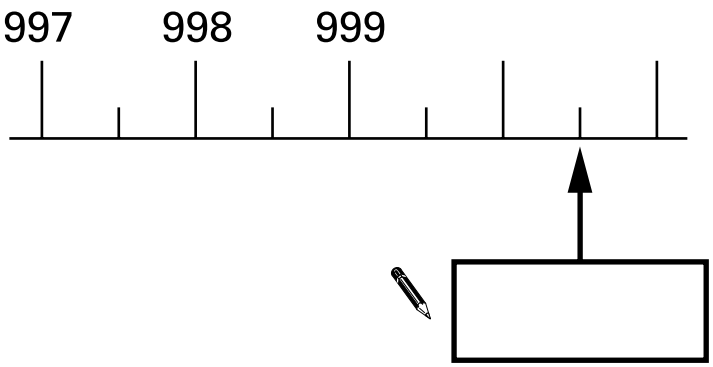

Here is part of a number line.

Write the number shown by the arrow.

14

1 mark

15

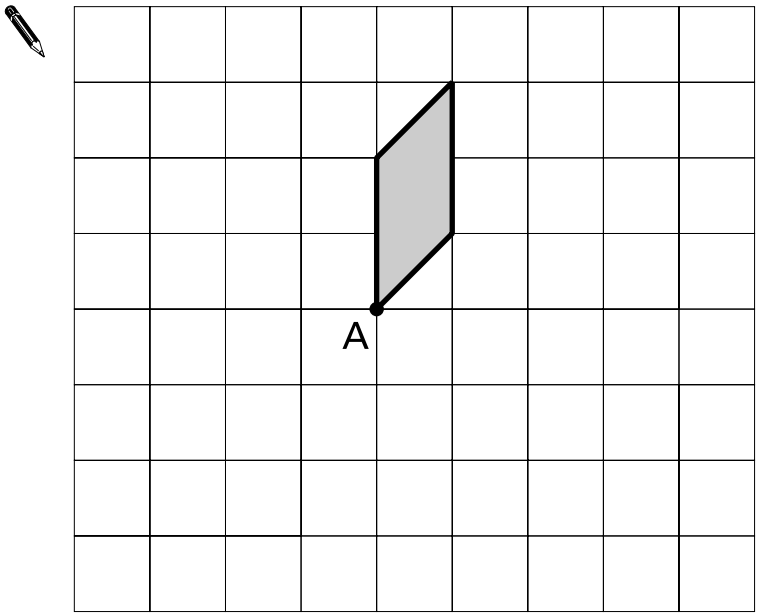

Here is a shaded shape on a grid.

The shape is **rotated 90° clockwise** about point **A**.

Draw the shape in its **new position** on the grid.

You may use tracing paper.

15

2 marks

16 Calculate **60%** of **765**

16

1 mark

Total

17 Put a tick (✓) in the correct box for each calculation.

Use a calculator.

The first one has been done for you.

	less than 1000	equal to 1000	more than 1000
8.9 x 9.9 x 11.9			✓
(786 – 387) ÷ 0.41			
95.4 + (91 x 9.95)			
12.5 x (21.1 + 58.9)			

17

2 marks

18 n stands for a number.

Complete this table of values.

n	$5n - 2$
20	
	38

18a

1 mark

18b

1 mark

19

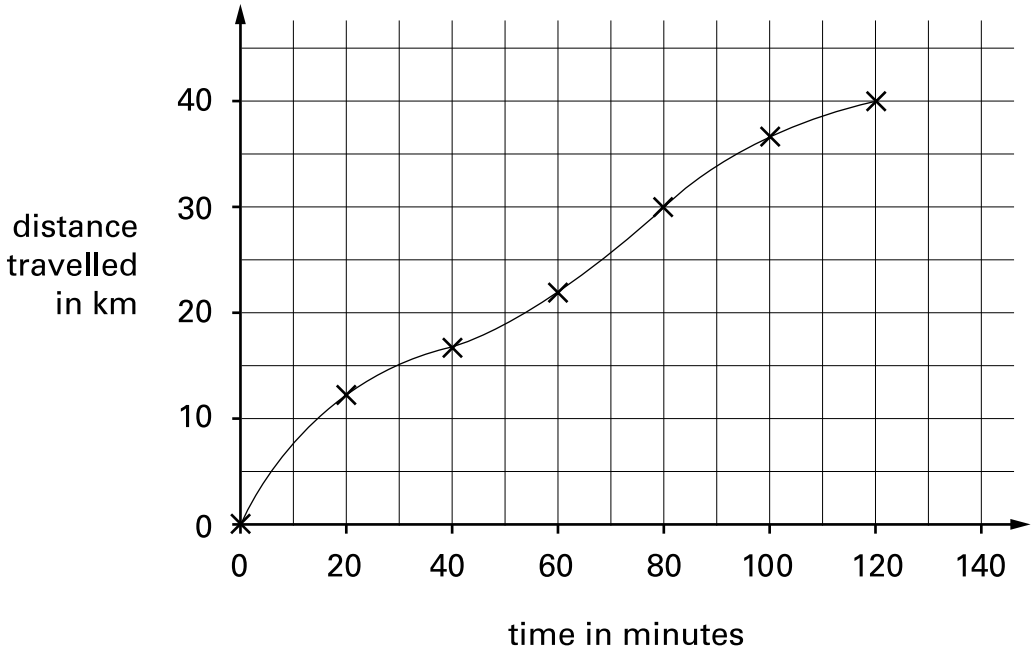

Carol went on a **40-kilometre** cycle ride.

This is a graph of how far she had gone at different times.

How many minutes did Carol take to travel the **last 10 kilometres** of the ride?

minutes 19a

1 mark

Use the graph to estimate the distance travelled in the **first 20 minutes** of the ride.

km 19b

1 mark

Carol says,

'I travelled further in the first hour than in the second hour'.

Explain how the graph shows this.

. . . . . .

. . . . . .

. . . . . .

19c

1 mark

Total

20

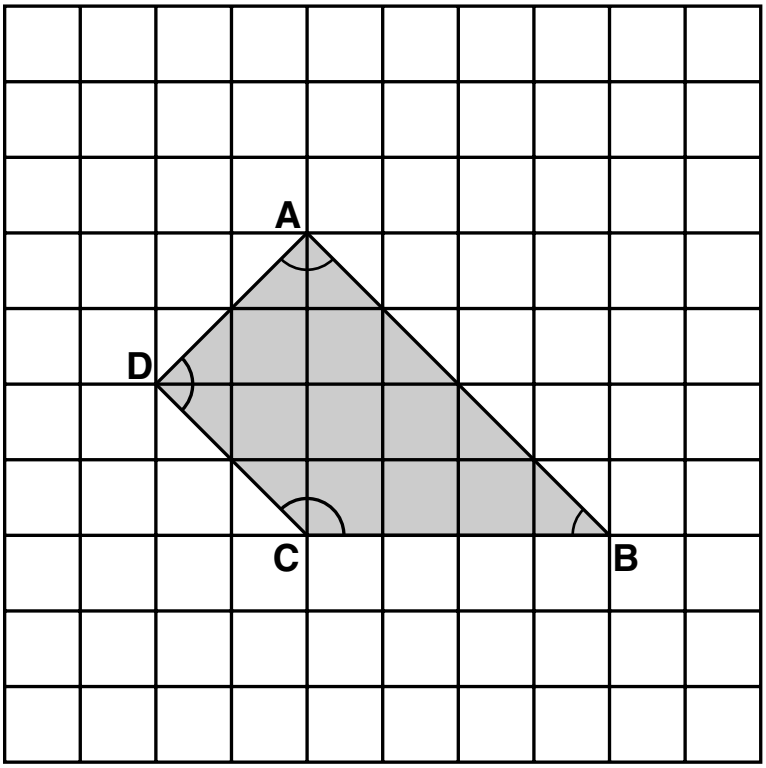

Here is a shape on a square grid.

For each sentence, put a tick (✓) if it is true.
Put a cross (✘) if it is not true.

Angle **C** is an **obtuse** angle. ☐

Angle **D** is an **acute** angle. ☐

Line **AD** is **parallel** to line **BC**. ☐

Line **AB** is **perpendicular** to line **AD**. ☐

20
2 marks

21

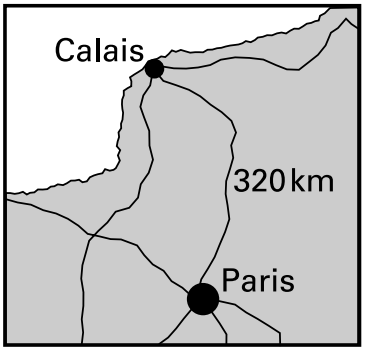

Here is a map of part of France.

The map shows that the distance from Calais to Paris is **320 kilometres.**

5 miles is approximately **8 kilometres**.

Use these facts to calculate the approximate distance in **miles** from Calais to Paris.

Show your **method.** You may get a mark.

miles

21a
2 marks

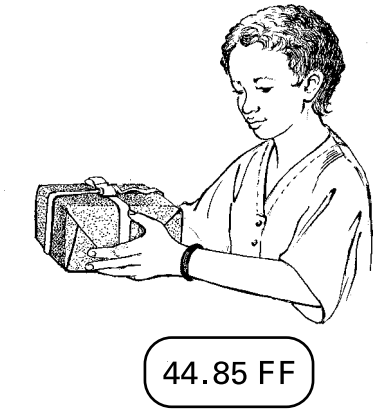

Samira bought this present in France.

She paid **44.85 French Francs** for it.

9.75 French Francs equal **£1**

What was the cost of the present in **pounds and pence**?

Show your **method.** You may get a mark.

£

21b
2 marks

Total

22 Katie made two spinners, **A** and **B**.

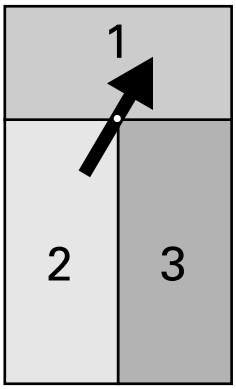

spinner A

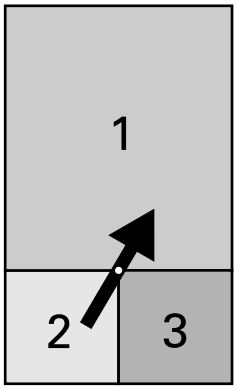

spinner B

She says,

'Scoring a 1 on spinner A is just as likely as scoring a 1 on spinner B'.

Explain why Katie is correct.

. . . . . .

. . . . . .

. . . . . .

22

1 mark

Total

[Blank page]

© Qualifications and Curriculum Authority 2000

QCA Key Stage 2 Team, 29 Bolton Street, London W1Y 7PD

Order refs:
QCA/00/508 (Pupil pack)
QCA/00/501 (Mark schemes pack)

99-4572